Understanding Multiplication: Arrays to Multiplication

Grade 2 Name: _____

Count shaded squares. Write the multiplication sentence.

Example: If 3 rows have 5 shaded squares each, write: 3 × 5 = 15 squares

(1)

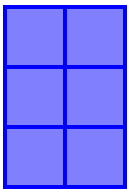

Count the shaded squares:

_____ × _____ = _____

(2)

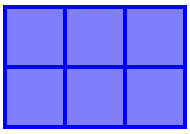

Count the shaded squares:

_____ × _____ = _____

(3)

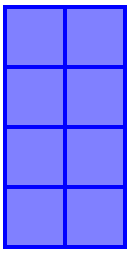

Count the shaded squares:

_____ × _____ = _____

(4)

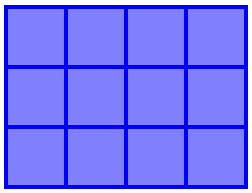

Count the shaded squares:

_____ × _____ = _____

(5)

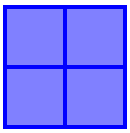

Count the shaded squares:

_____ × _____ = _____

(6)

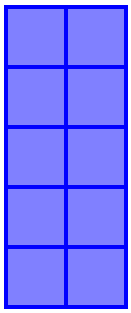

Count the shaded squares:

_____ × _____ = _____

(7)

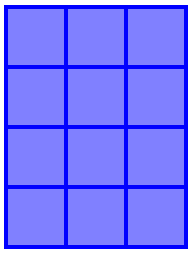

Count the shaded squares:

_____ × _____ = _____

(8)

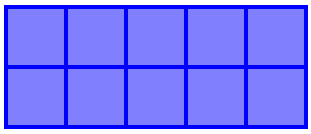

Count the shaded squares:

_____ × _____ = _____

(9)

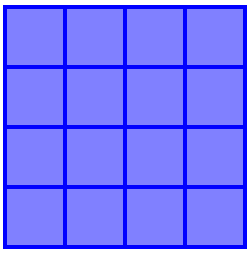

Count the shaded squares:

_____ × _____ = _____

(10)

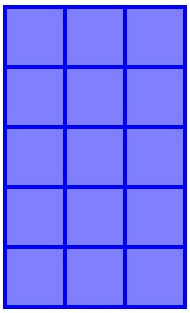

Count the shaded squares:

_____ × _____ = _____