Understanding Fractions: What is a Fraction?

Grade 2 Name: _____

Write the fraction of the shaded part.

Example: 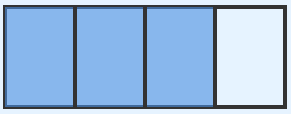 = $\frac{3}{4}$

(1) 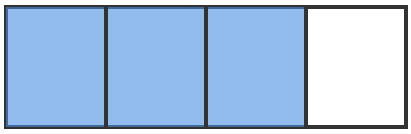

_____

(2) 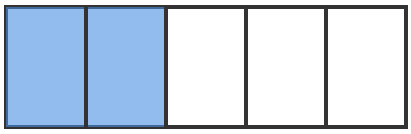

_____

(3) 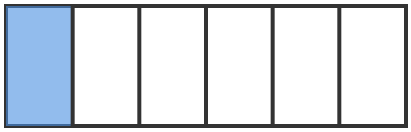

_____

(4) 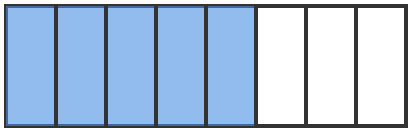

_____

(5) 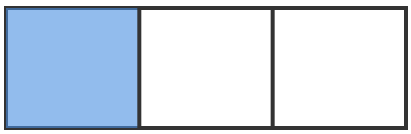

_____

(6) 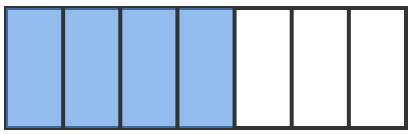

_____

(7) 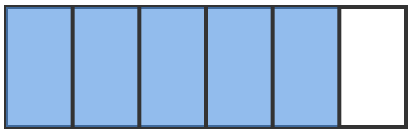

_____

(8) 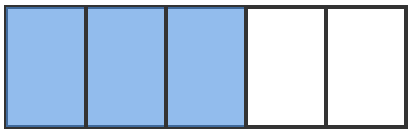

_____

(9)

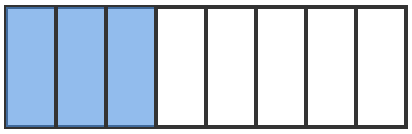

(10)

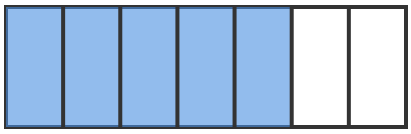